Name:_____

Date:_____

WHAT'S THAT FRACTION?

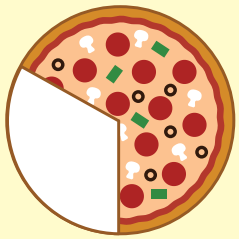

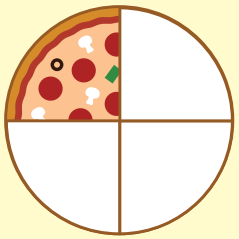

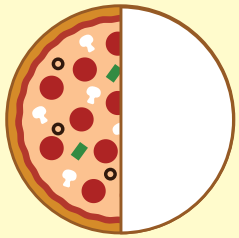

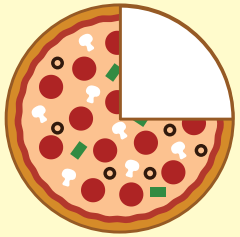

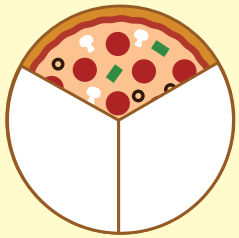

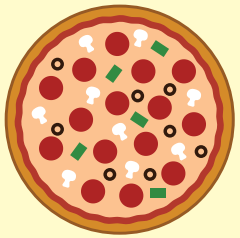

$\frac{1}{3}$ $\frac{1}{2}$

$\frac{3}{4}$ $\frac{2}{3}$

$\frac{1}{4}$ 1

Name:_____

Date:_____

WHAT'S THAT FRACTION?

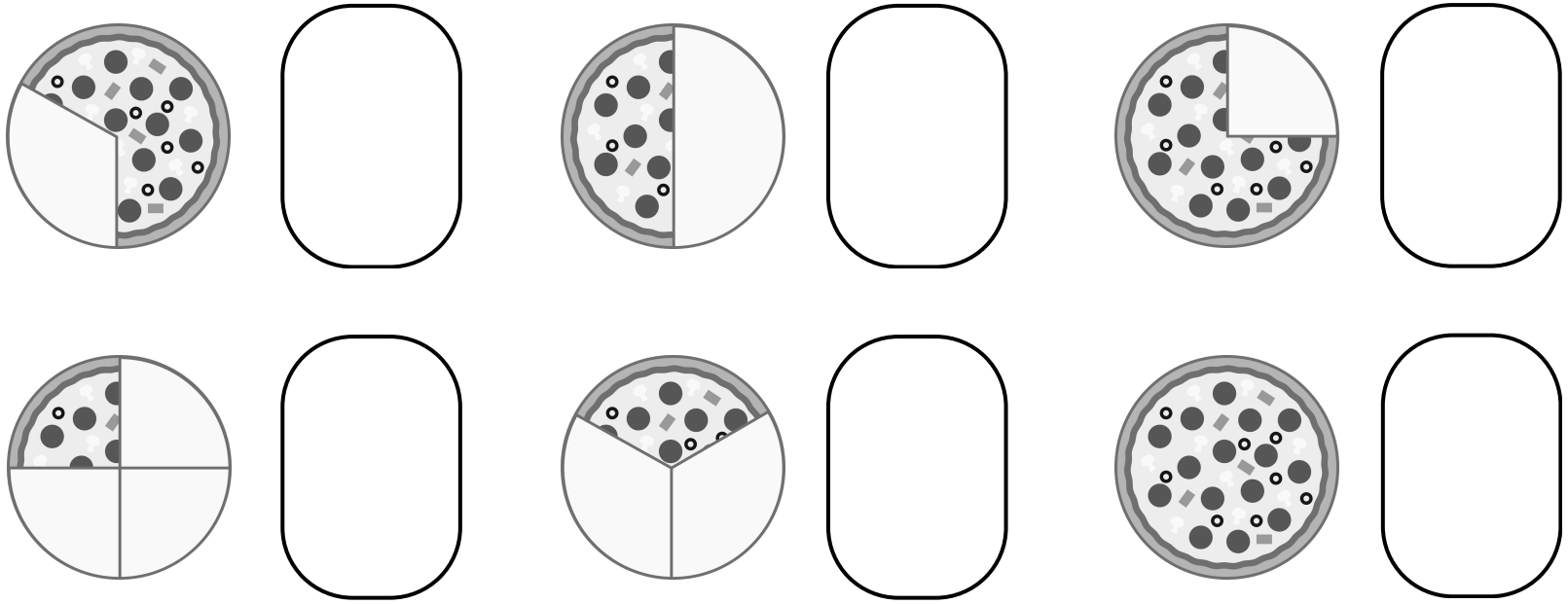

Write the correct fraction in the blank space next to each diagram.

Name:_____

Date:_____

WHAT'S THAT FRACTION?

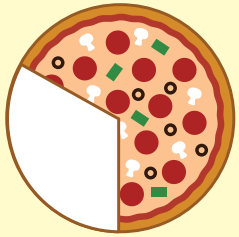

$\frac{2}{3}$

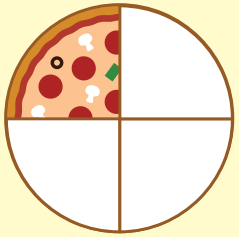

$\frac{1}{4}$

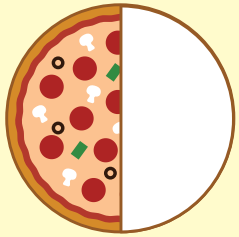

$\frac{1}{2}$

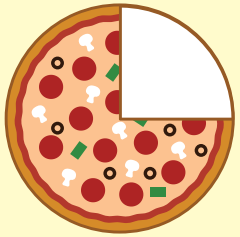

$\frac{3}{4}$

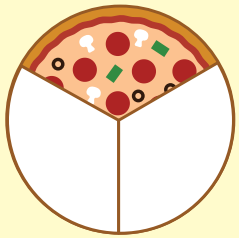

$\frac{1}{3}$

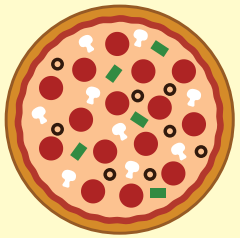

1

ANSWER KEY

$\frac{1}{3}$ $\frac{1}{2}$

$\frac{3}{4}$ $\frac{2}{3}$

$\frac{1}{4}$ 1

Name:_____

Date:_____

WHAT'S THAT FRACTION?

ANSWER KEY

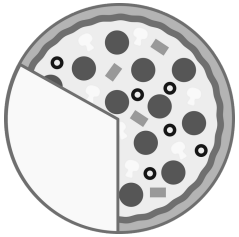

$\frac{2}{3}$

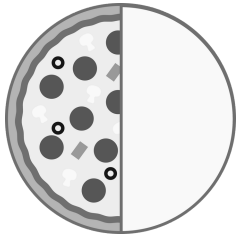

$\frac{1}{2}$

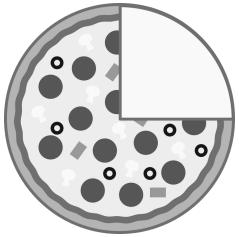

$\frac{3}{4}$

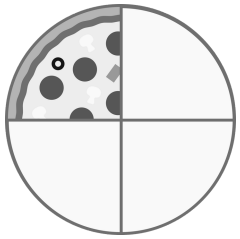

$\frac{1}{4}$

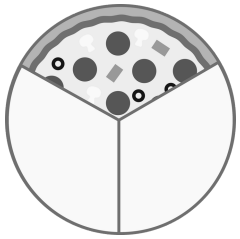

$\frac{1}{3}$

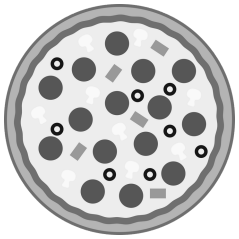

1