Name: _____ Date: _____

INTRODUCTION TO

3D Shapes

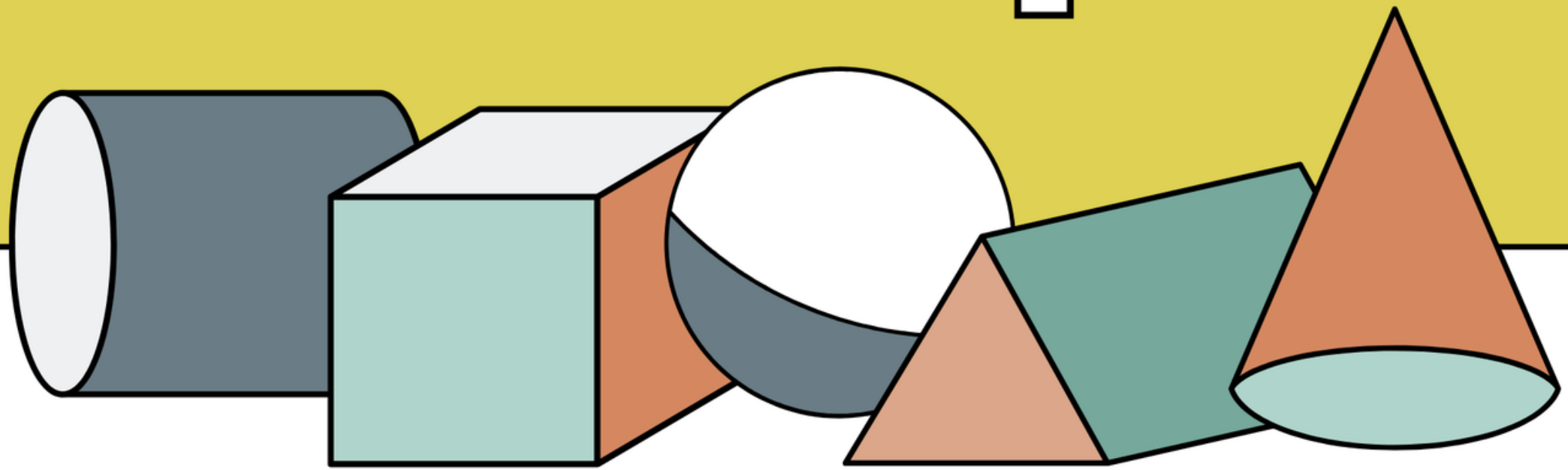

INTRODUCTION TO 3D Shapes

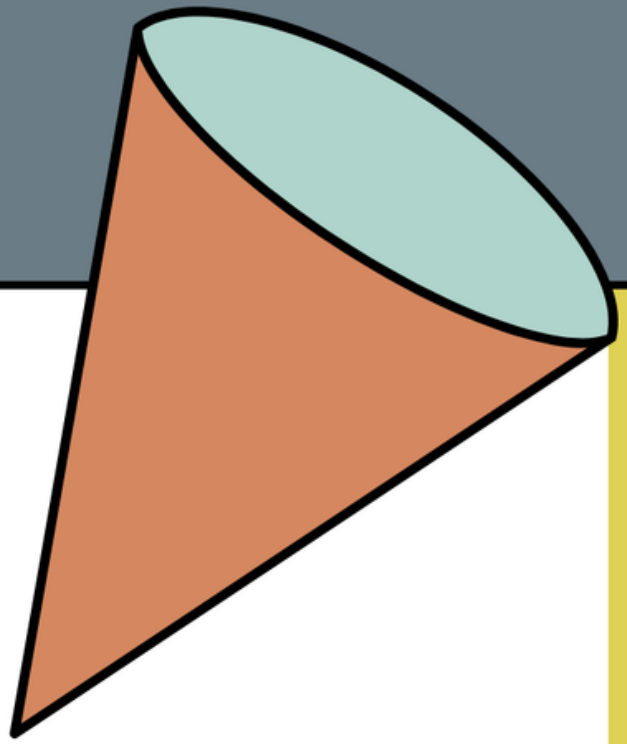

Learning Intention:

To develop our understanding of 2D shapes, 3D object.

Success Criteria:

- Name, describe and represent 2D shapes
- Recognise that flat surfaces of 3D objects can be named as 2D shapes
- Explore familiar 3D objects by sorting, stacking, describing, and making representations

Fun free learning printables from www.elitescholaracademy.com

TRACE IT	WRITE IT	DRAW IT
2D SHAPES circle	_____	
square	_____	
rectangle	_____	
triangle	_____	

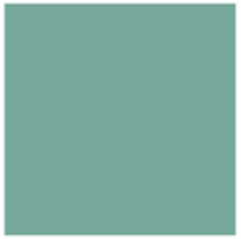

Instructions: Name the 2D shapes and describe their attributes below:

2D SHAPES

Name: _____

Description:

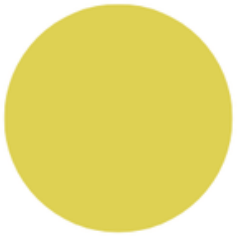

Name: _____

Description:

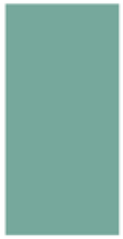

Name: _____

Description:

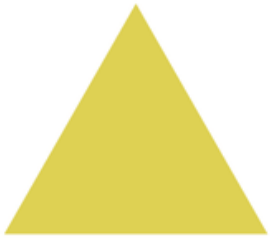

Name: _____

Description:

Fun free learning printables from www.elitescholaracademy.com

Instructions: Draw and label the 2D shapes you see in each of the 3D shapes below:

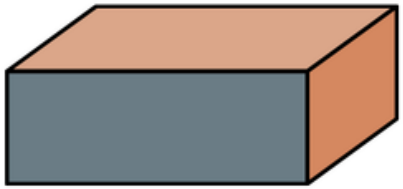

I spy....

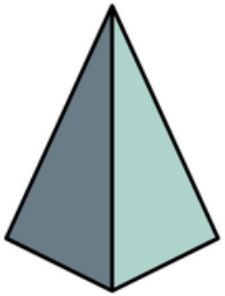

I spy....

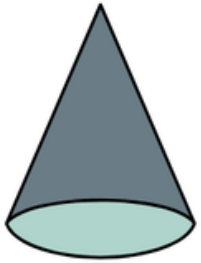

I spy....

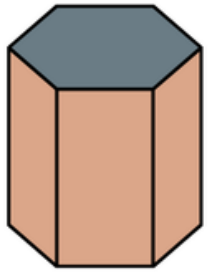

I spy....

Instructions: Draw and label the 2D shapes you see in each of the 3D shapes below:

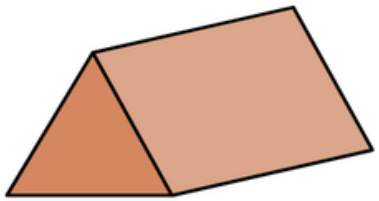

I spy....

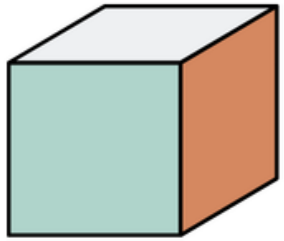

I spy....

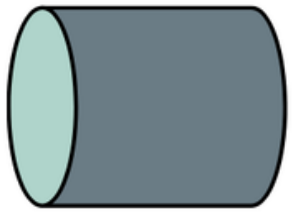

I spy....

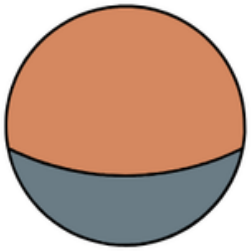

I spy....

Fun free learning printables from www.elitescholaracademy.com

Instructions: Draw and label the shape you would see from each of the angles listed below:

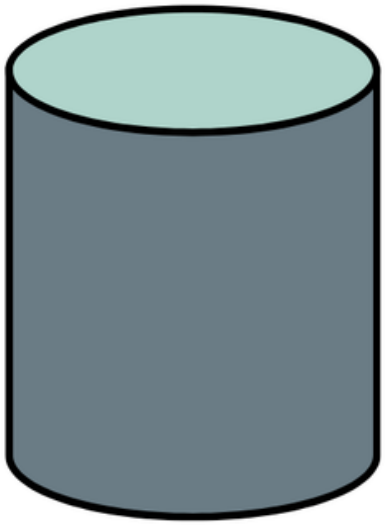	Top view	Bottom view	Side view
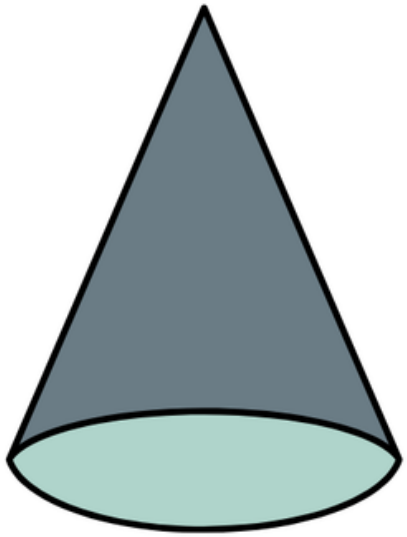	Top view	Bottom view	Side view

Fun free learning printables from www.elitescholaracademy.com

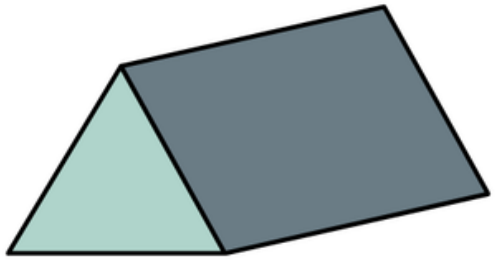	Top view	Bottom view	Side view
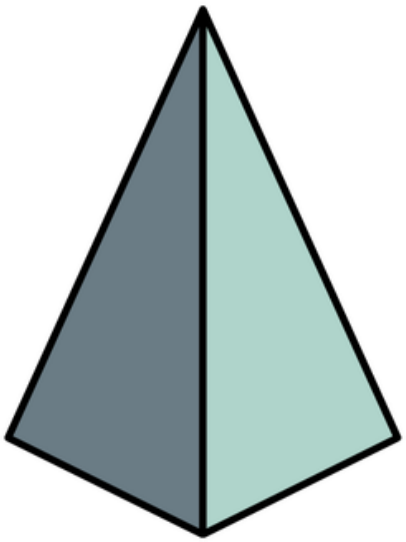	Top view	Bottom view	Side view

IN THE WILD

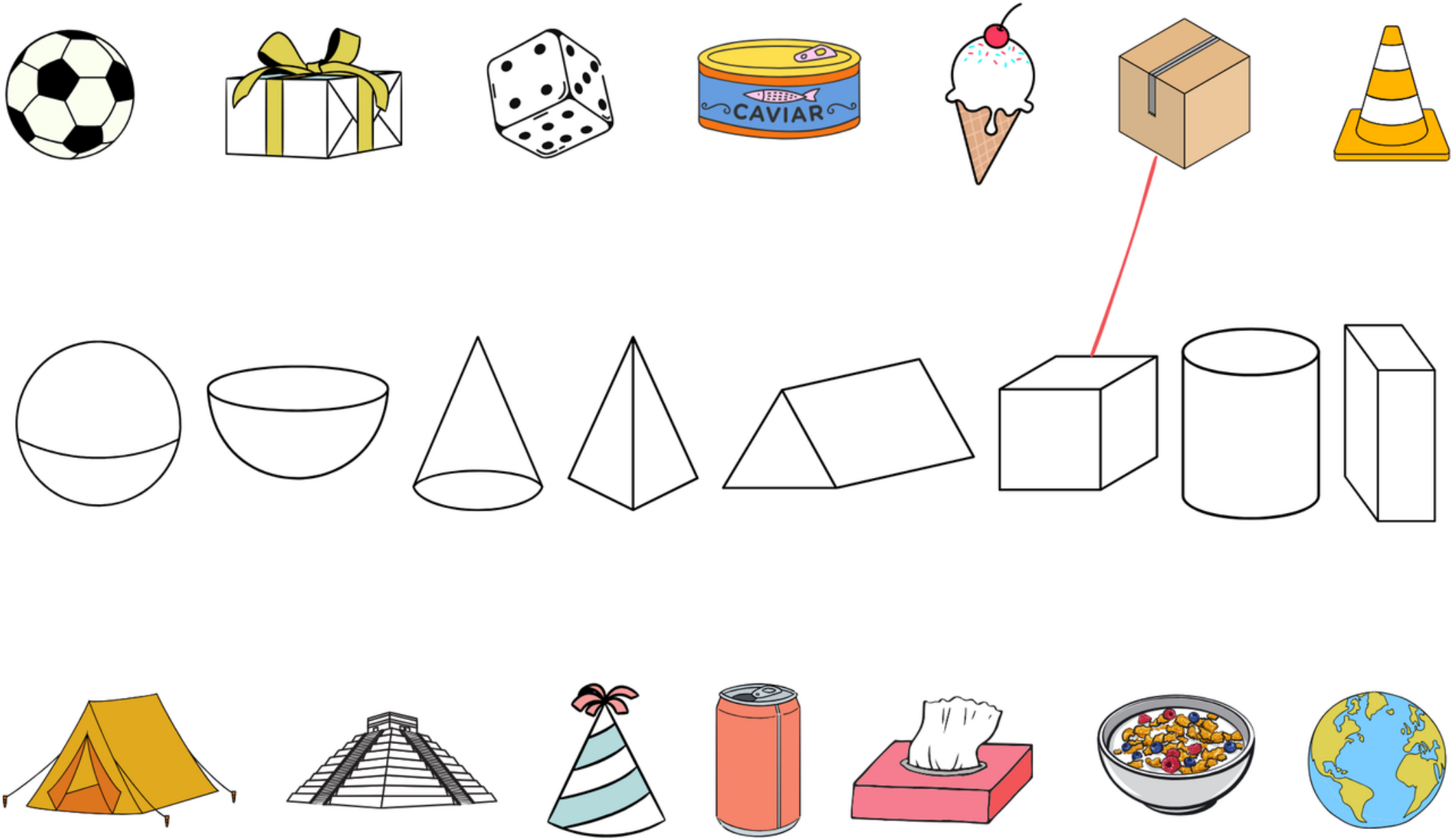

Instructions: Draw lines to match the real-life objects to their 3D shapes:

WHO AM I?

Instructions: Read the descriptions in each box, then draw a line to the 3D shape it resembles:

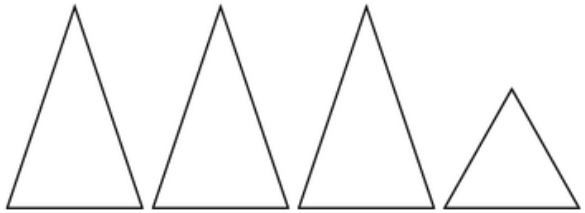

I am made up of 4 triangles:

I am made up of 6 squares:

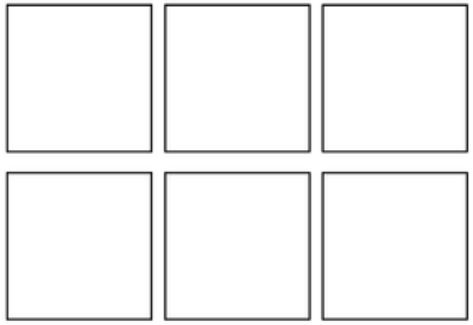

I am made up of 4 larger rectangles and 2 smaller rectangles:

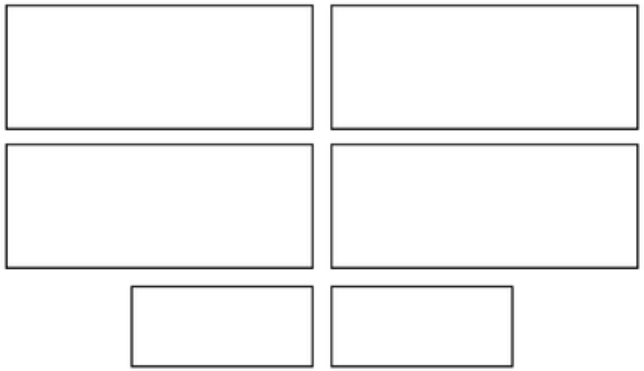

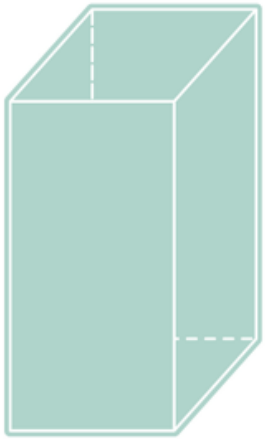

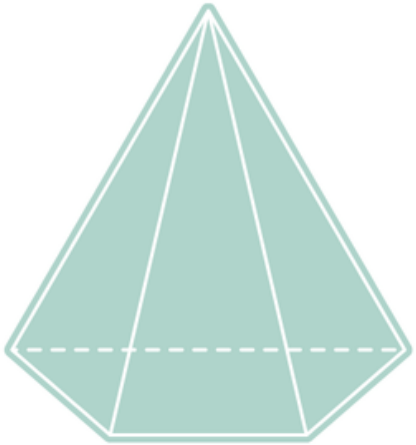

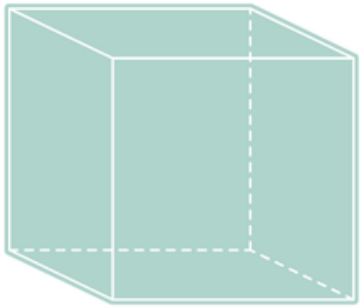

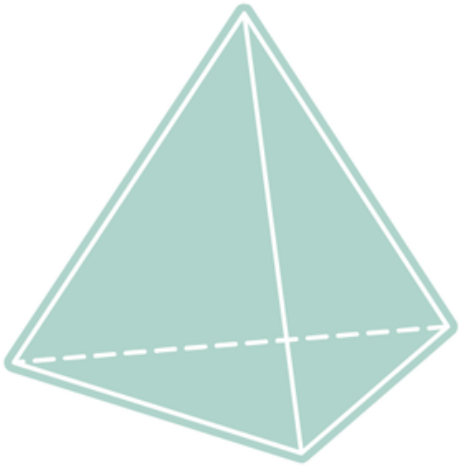

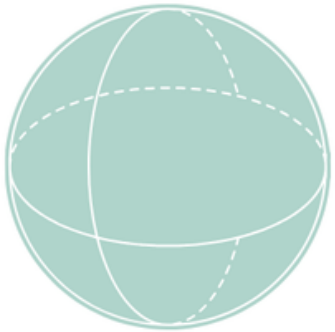

TRACE IT	WRITE IT	DRAW IT
3D SHAPES		
cone		
cube		
pyramid		
cylinder		

	TRACE IT	WRITE IT	DRAW IT
3D SHAPES	sphere	_____	
	prism	_____	
	rectangular prism	_____	
	triangular prism	_____	

Instructions: Name the 3D shapes and describe their attributes below:

3D SHAPES

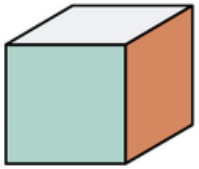

Name: _____

Description:

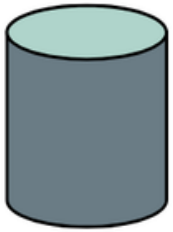

Name: _____

Description:

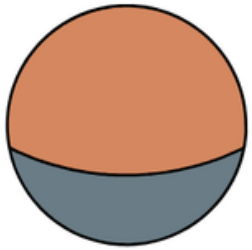

Name: _____

Description:

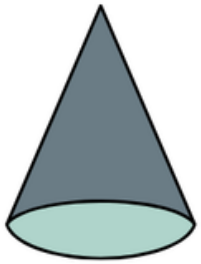

Name: _____

Description: