**Name** _____ **Date** _____

Estimate the value:

$$47 \times 23$$

Estimate the value:

$$7.63 + 28.9$$

Estimate the value:

$$58.6 - 17.09$$

Estimate the value:

$$639 \div 83$$

Estimate the value:

$$\frac{63.7 + 98.2}{38.9}$$

Estimate the value:

$$\frac{14.6 \times 43.2}{0.516}$$

Estimate the value:

$$\frac{3.9^2}{1.36 \times 7.68}$$

Estimate the value:

$$\frac{16.65 + 59.36}{\sqrt{65}}$$